Name_____ Date _____

How many of each?

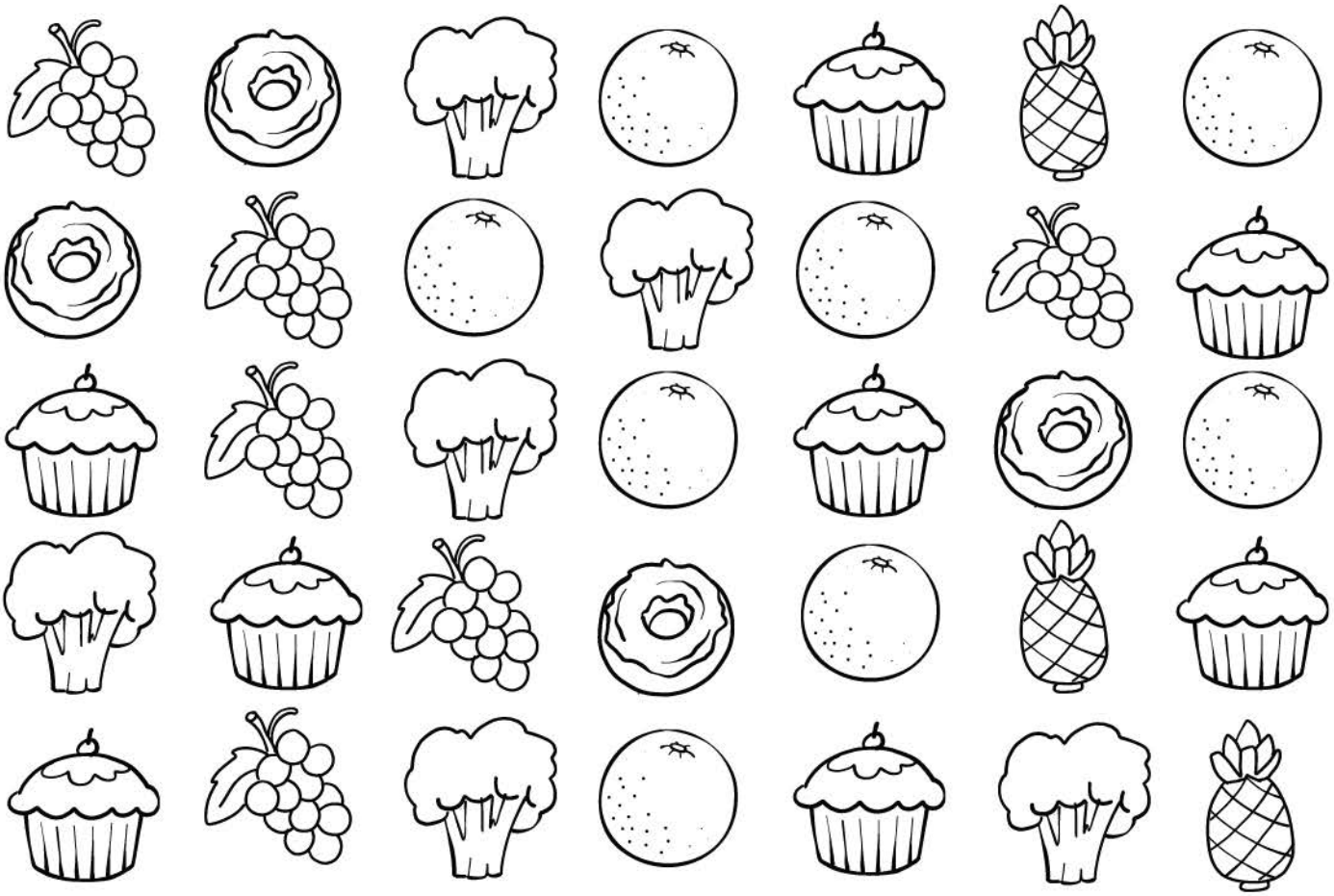

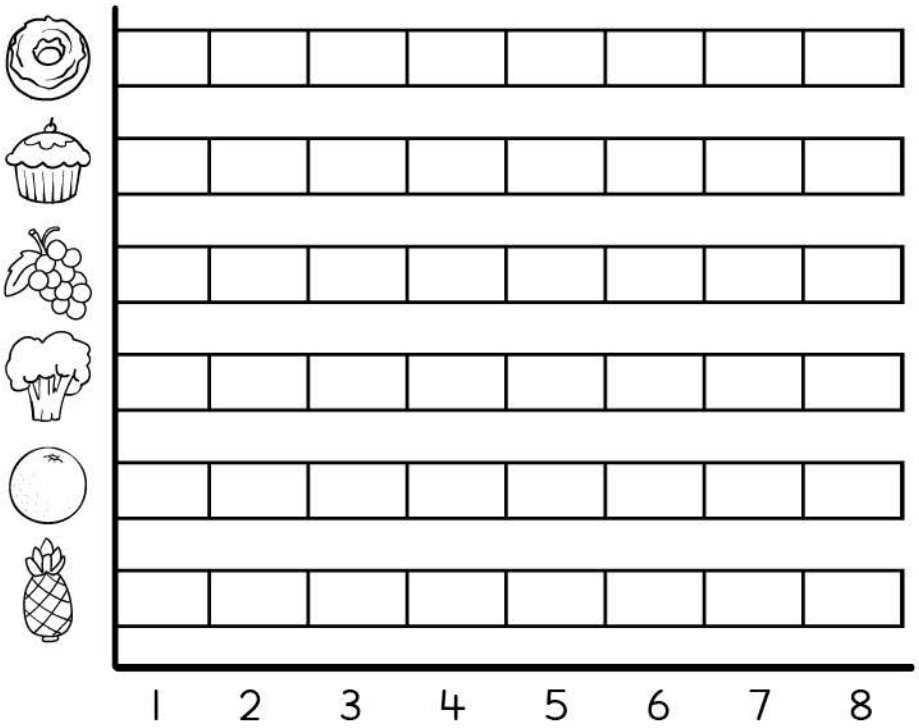

How many of each object can you count? Write the number down.

www.cleverlearner.com